Which number is missing?

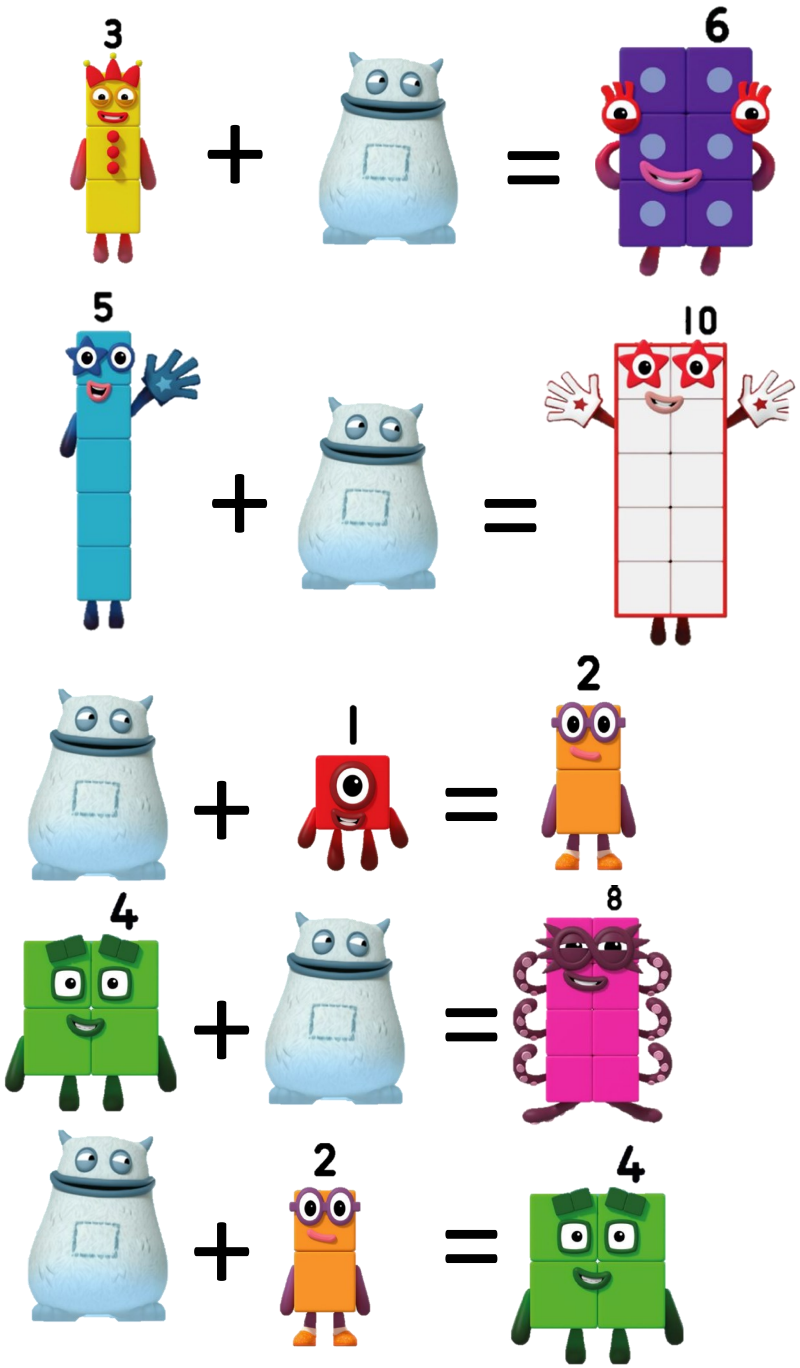

Can you write the calculation?