Friday 3rd July- Maths

1 A book shop records the number of books sold each day for a week.

Day	Number of Books Sold
Monday	
Tuesday	
Wednesday	
Thursday	
Friday	

= 8 books

On which day are the least books sold?

_____

How many more books are sold on Thursday than Wednesday?

_____

35 more books are sold on Saturday than Friday.
How many books are sold on Saturday?

_____

2

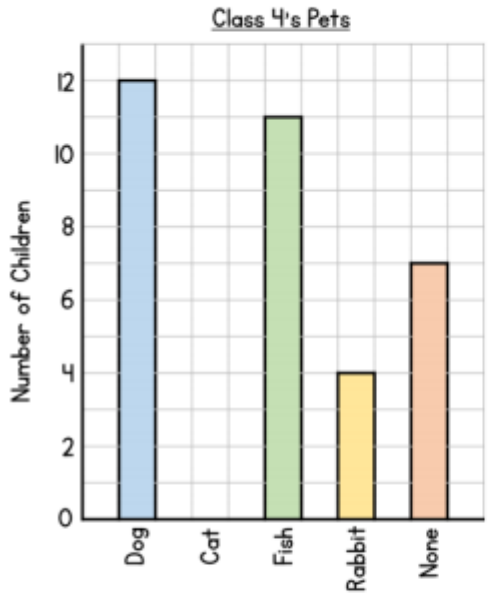

The bar chart shows the pets that children have in Class 4

Animal	Number of Children
Dog	
Cat	8
Fish	11
Rabbit	
None	7

Use the bar chart to complete the table.

Complete the bar chart to show the number of children who have cats.

There are only 32 children in the class.
Why is the total more than this?

3

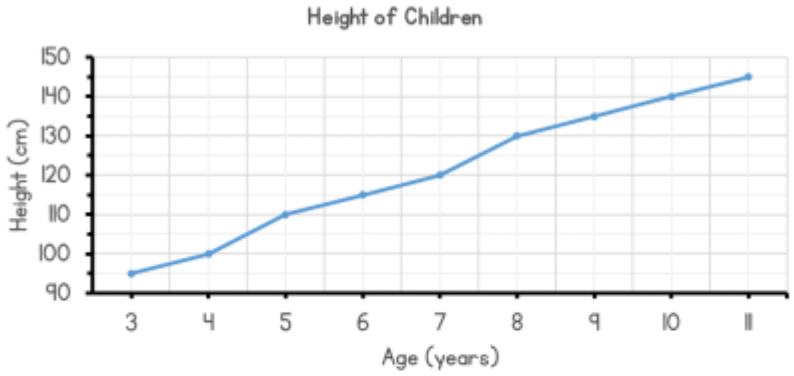

Here is a graph to show the average height of 3 to 11 year olds.

What is the height of a 6 year old child?

_____ cm

What is the difference in height between a 3 year old and a 7 year old?

_____ cm

How many centimetres does a child grow between 10 and 11 years old?

4 Here is a table to show the number of people who visited the cinema.

	Number of people at 1pm	Number of people at 6pm
Screen 1	128	246
Screen 2	54	375
Screen 3	98	271

Which screen had the least number of people at 6pm?

_____

How many more people were in screen 2 at 6pm than 1pm?

_____